Simple Machines Worksheet

NAME	Homework DRAW/PASTE EXAMPLE	WebQuest DESCRIBE HOW IT WORKS	*WebQuest* ADD 1 MORE EXAMPLE
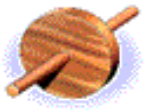 Wheel and axle			
Pulley 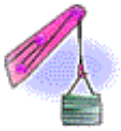			
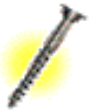 Screw			
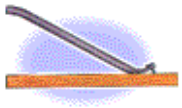 Lever			

Worksheet

Simple Machines Worksheet

NAME	Homework DRAW/PASTE EXAMPLE	WebQuest DESCRIBE HOW IT WORKS	*WebQuest* ADD 1 MORE EXAMPLE
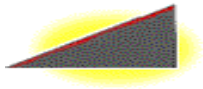 Inclined plane			
Wedge 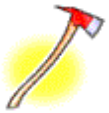			
WEBQUEST	DIAGRAM	Name each simple machine in the compound machine	What Work Does the Compound Machine Do (Use the words force, gravity, motion and/or friction?)
COMPOUND MACHINE Draw 1 compound machine and identify any simple machines in it			